Complete the table.

Number	Tens and Ones	Ten Frame	Straws	Words
26	2 tens 6 ones			Twenty-six
	___ tens ___ ones		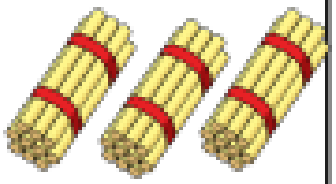	Thirty
	___ tens ___ ones	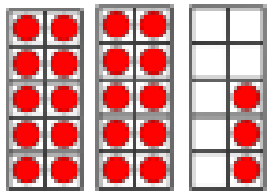		
	___ tens ___ ones			Seventeen

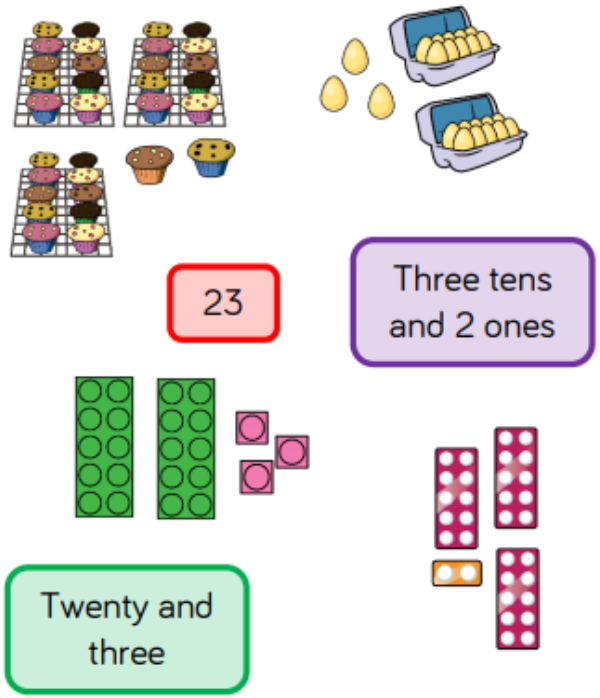

Sort the representations in to two groups.

Explain how you have sorted them.

Can you add your own representations?