Year 1 Maths Friday 5th February 2021

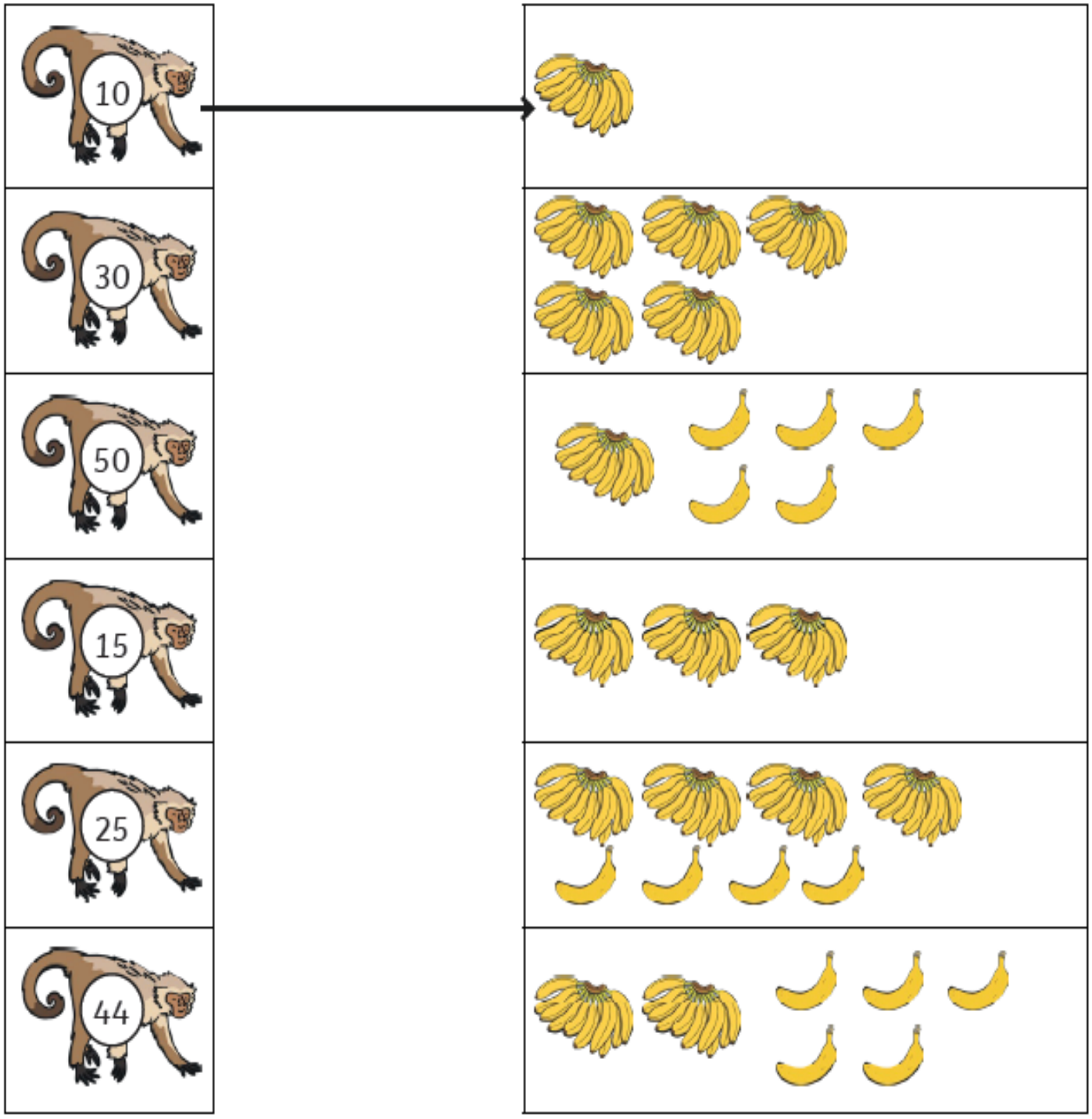

Monkey number 10 has 10 bananas. Can you match the other monkeys with their bananas?

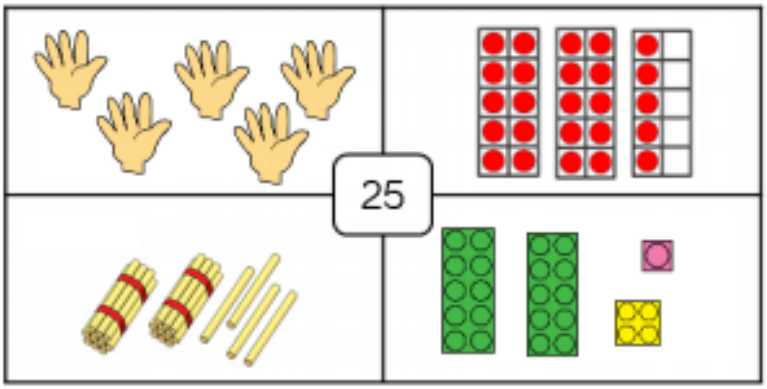

How many different ways can you represent the following numbers?

Here is an example for 25

- 34
- 28
- 40
- 16

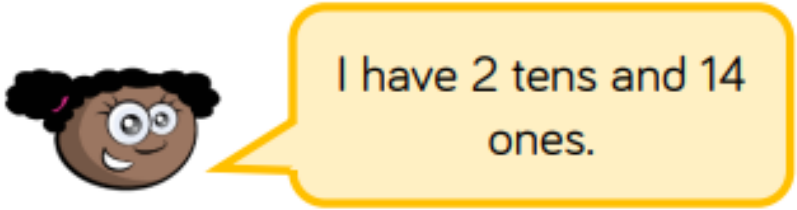

Whitney says,

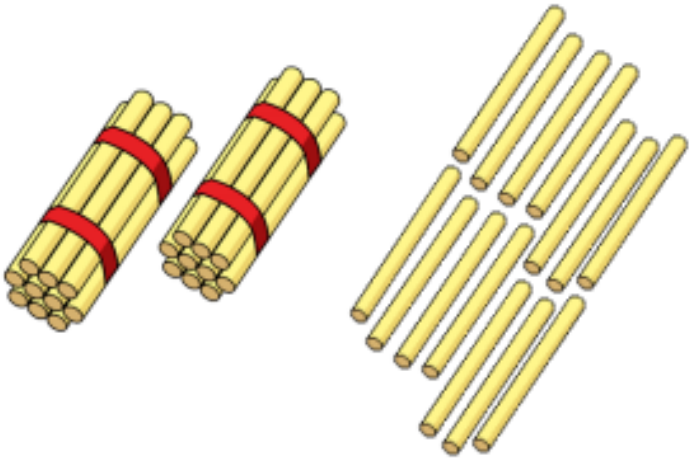

How many straws does Whitney have?