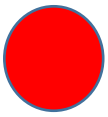

Tuesday 2nd February 2021

Complete the table for each shape

Shape	Name of shape	Number of sides	Number of vertices
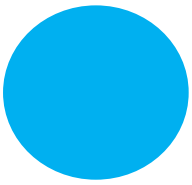			
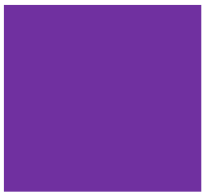			
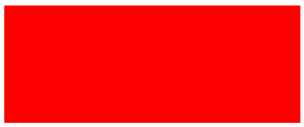			
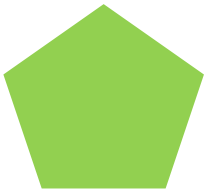			
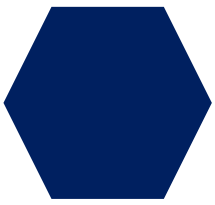			
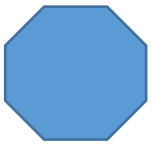			

Triangle Square Circle

Rectangle Hexagon Octagon Pentagon